名前：＿＿＿＿＿＿＿＿＿＿＿＿＿＿＿＿.

割り切れるまで計算してください

(01) 31÷8	(02) 75÷6	(03) 14÷5	(04) 33÷8
こたえ：	こたえ：	こたえ：	こたえ：

＿＿＿＿＿分＿＿＿＿＿秒

Copyright © Alpha.Inc All Rights Reserved.